www.agaram.lk

සියලුම හිමිකම් ඇවිරිණි.
All Rights Reserved

PROVINCIAL DEPARTMENT OF EDUCATION - NORTH WESTERN PROVINCE

SECOND TERM TEST - 2019

Grade 06 **Health and Physical Education** **Two Hours**

Name / Index No. :

Part - I

- **Answer all questions. Underline the most suitable answer.**

01 An active person with a proper nutritional level can develop.

(i) Physical health (ii) Mental health (iii) Social health

02 According to the B.M.I, an obese person belongs to the,

(i) green colour zone (ii) orange colour zone (iii) dark purple zone

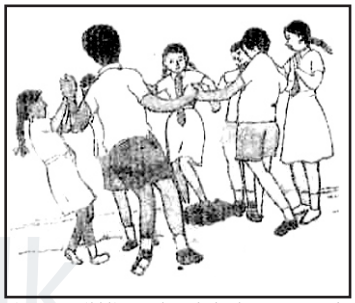

03 The minor game depicted by the following diagram is,

(i) changing trees

(ii) stepping on poison

(iii) who is the king

04 A factor that should be concerned when resources are being used is,

(i) spending much money (ii) using them carefully (frugality) (iii) prioritizing needs

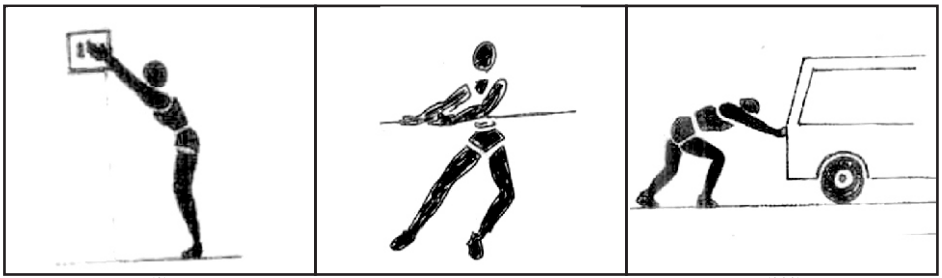

05 The diagram that depicts the correct posture is,

(i) (ii) (iii)

- **Put a tick (✓) or a cross (×) in the given brackets.**

06 Mental wellbeing is improved by meditating. ( )

07 You should care only of yourself when your needs are being fulfilled. ()

08 It is advisable to wear high heeled shoes to walk correctly. ( )

09 Food items that are rich in mineral salt and vitamins should be consumed for growing of the body. ( )

agaram.lk

Agaram.LK - Keep your dreams alive!

Agaram.LK - Keep your dreams alive!

10 We can engage in minor games in our leisure time. ( )

- **Choose the most suitable answer from the brackets for the following questions.**

(Iodine / standing ease / social / WASH / SMART / mental)

11 ..... health is improved by working as a team.

12 To face the day to day challenges successfully is .....

13 It is better to take the posture of ..... when you are listening to a lecture.

14 Deficiency of ..... may cause goitre.

15 The concept of water, sanitation and hygiene is known as .....

- **Select and match the most suitable answer for the part 'A' from the 'B'.**

	A	B
16	"Hathmaluwa", "Munkiribath" ,"Mixed green melluma"	(a) Ethics.
17	Diabetes, Heart attack, Cancer	(b) Non communicable diseases.
18	Not to consume too cold and too hot food.	(c) belongs to net ball.
19	Shooting the ball through the ring successfully	(d) helps to keep teeth healthy.
20	Obeying to correct customs and traditions	(e) mixed food.

(2 x 20 = 40)

Agaram.LK - Keep your dreams alive!
Agaram.LK - Keep your dreams alive!
agaram.lk

Part - II

- **The first question is compulsory and answer four (4) more questions.**

01 Ramani got up early in the morning and took her breakfast with rice, fish and carrot sambol, and after that she left home for school happily after worshiping parents.

The teachers paid much attention to the weight and appearance of the children, at the morning assembly.

(i) Write 02 good qualities from the passage that Ramani has. (02 m.)

(ii) To which field does " being happy" belong in improving total health. (02 m.)

(iii) Write a feature from the passage that depicts spiritual well being. (02 m.)

(iv) From which food item of the breakfast does Ramani get carbohydrates. (02 m.)

(v) Name the food item that gives micronutrients to Ramani. (02 m.)

(vi) Name an instance in which every child is standing attention in the morning assembly. (02 m.)

(vii) What is the posture that you should keep when the principal is giving you a very short message? (02 m.)

(viii) Write 02 factors that may help to keep our appearance. (02 m.)

(ix) Write 02 postures that you may keep at school. (02 m.)

(x) Name two persons who help for your well being at school. (02 m.)

(02 m.)

(Total 10 m.)

02 We need secondary factors as well as basic factors for our survival.

(i) Name two basic needs. (02 m.)

(ii) Write two facts that should be concerned in fulfilling needs and desires. (04 m.)

(iii) Following are some of the items that your mother has bought from the fair. Categorize them into needs and desires. (rice, doll, vegetables, beautiful, flower, plants) (04 m.)

(Total 10 m.)

03 Consuming a balance diet is essential for the well being of man.

(i) Write 02 food items that you choose for a healthy meal. (02 m.)

(ii) Name two nutritional problems that may occur when getting reduced amounts of macro nutrients and micro nutrients. (04 m.)

(iii) Draw a picture of a food plate that should comprise the nutrients for a balanced diet and name the food items. (04 m.)

(Total 10 m.)

04 Personal hygiene is important to lead a healthier life.

(i) Write 02 good habits that you can follow to keep a good personal hygiene. (02 m.)

(ii) Write 02 things that you can do to keep the school environment clean. (04 m.)

(iii) Write by one habit that you can use to keep the following parts of the body clean.

a. Skin b. Nails c. Hair d. Teeth (04 m.)

(Total 10 m.)

Agaram.LK - Keep your dreams alive!

Agaram.LK - Keep your dreams alive!

agaram.lk

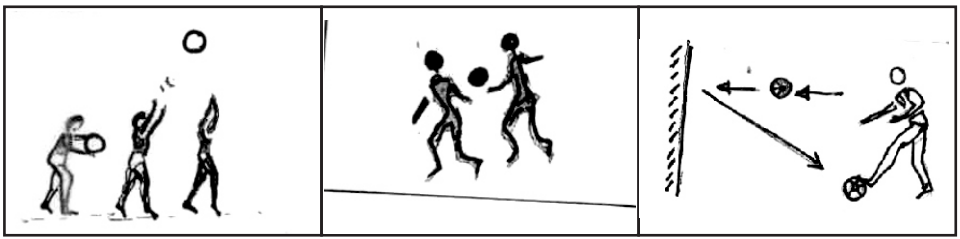

05 The following diagrams show some of the activities used for controlling the ball of some games.

A B C

(i) Name the games at "A, B and C ". (02 m.)

(ii) Write 03 advantages of engaging in sports. (03 m.)

(iii) Write 02 disadvantages of breaking rules of sports. (04 m.)

(Total 10 m.)

06 Physical, mental and social ability of doing day to day activities successfully is known as fitness.

(i) Copy the following table into you answer paper and complete it.

	Fitness	What can be done to maintain
a.	Physical	.....
b.	Mental	.....
c.	Social	.....

(03 m.)

(ii)

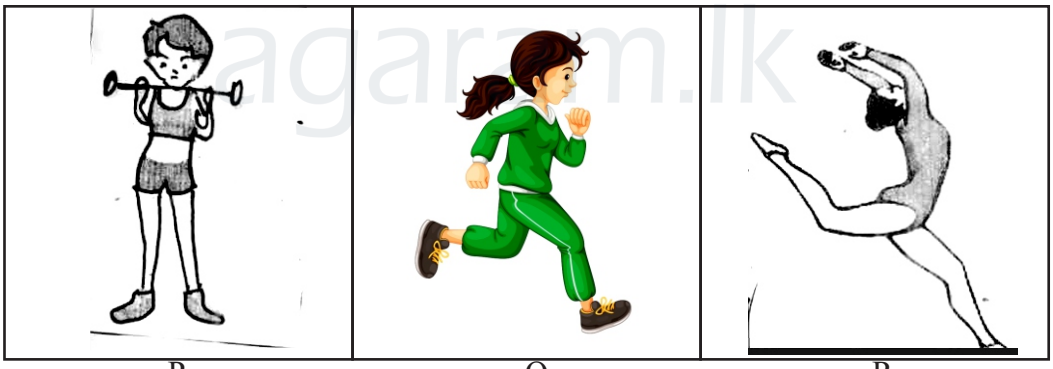

The following pictures show three physical fitness factors, Name them.

P Q R

(03 m.)

(iii) Write two things that you can do to develop physical fitness factors.

(04 m.)

(Total 10 m.)

07 A regular repeated pattern of movement or sound is called "rhythm"

(i) What is the rhythmic activity that all students of the school engage in. (0 2 m.)

(ii) Name 04 rhythmic movements that you learnt. (04 m.)

(iii) Write 02 advantages of engaging in rhythmic activities. (04 m.)

(Total 10 m.)

Agaram.LK - Keep your dreams alive!
Agaram.LK - Keep your dreams alive!
agaram.lk